Minusaufgaben mit ganzen Zehnern

1

95 - 40 =	69 - 60 =
83 - 10 =	74 - 30 =
61 - 50 =	77 - 20 =
93 - 50 =	82 - 60 =
41 - 20 =	54 - 30 =

43
55
11
22
44
73
9
21
24
57

erstellt von Andrea Höpp-Vrzak für den Wiener Bildungsserver
www.lehrerweb.at www.kidsweb.at www.elternweb.at

1

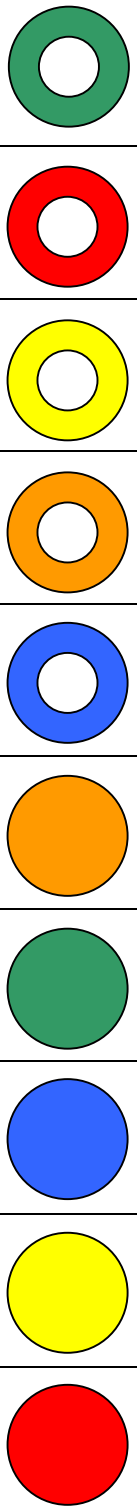

Minusaufgaben mit ganzen Zehnern

2

47 - 40 =	87 - 60 =
67 - 10 =	41 - 30 =
52 - 50 =	66 - 20 =
93 - 60 =	82 - 50 =
47 - 30 =	54 - 20 =

2
57
11
46
33
34
32
17
7
27

erstellt von Andrea Höpp-Vrzak für den Wiener Bildungsserver
www.lehrerweb.at www.kidsweb.at www.elternweb.at

2

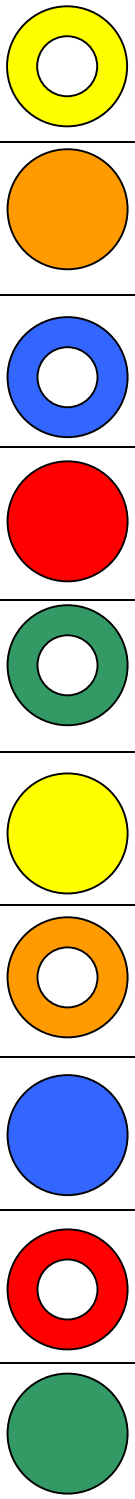

Minusaufgaben mit ganzen Zehnern

3

64 - 40 =

98 - 60 =

76 - 10 =

83 - 30 =

77 - 40 =

93 - 70 =

82 - 70 =

41 - 40 =

85 - 30 =

54 - 40 =

53

56

23

12

37

38

1

14

24

55

erstellt von Andrea Höpp-Vrzak für den Wiener Bildungsserver
www.lehrerweb.at www.kidsweb.at www.elternweb.at

3

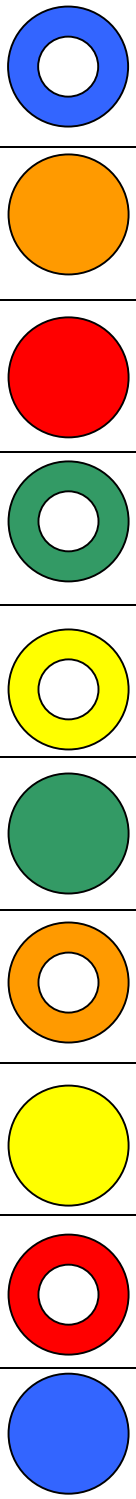

Minusaufgaben mit ganzen Zehnern

4

89 - 40 =

75 - 30 =

97 - 60 =

71 - 40 =

94 - 50 =

62 - 30 =

34 - 20 =

65 - 10 =

31 - 30 =

59 - 30 =

31

37

55

32

44

45

14

49

29

1

erstellt von Andrea Höpp-Vrzak für den Wiener Bildungsserver
www.lehrerweb.at www.kidsweb.at www.elternweb.at

4

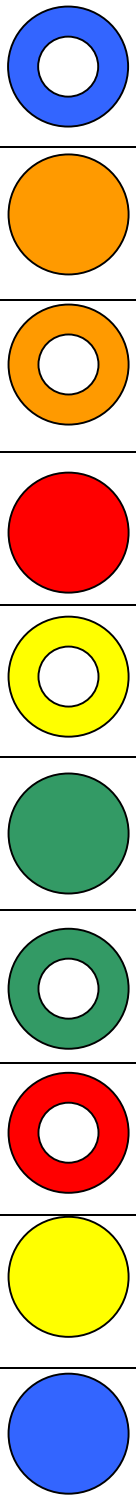

Minusaufgaben mit ganzen Zehnern

5

59 - 30 =

96 - 50 =

78 - 60 =

87 - 70 =

55 - 20 =

83 - 60 =

85 - 70 =

74 - 50 =

97 - 30 =

62 - 60 =

17

15

23

67

35

29

24

2

18

46

erstellt von Andrea Höpp-Vrzak für den Wiener Bildungsserver
www.lehrerweb.at www.kidsweb.at www.elternweb.at

5

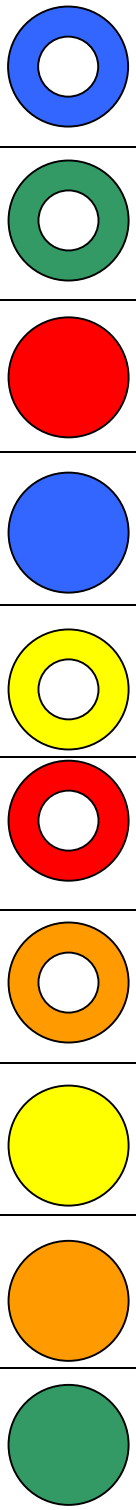