Plusaufgaben mit ganzen Zehnern

1

32 + 30 =	51 + 10 =
45 + 50 =	17 + 20 =
69 + 10 =	48 + 30 =
72 + 20 =	26 + 40 =
84 + 10 =	35 + 40 =

92
62
79
66
37
95
61
94
75
78

erstellt von Andrea Höpp-Vrzak für den Wiener Bildungsserver
www.lehrerweb.at www.kidsweb.at www.elternweb.at

1

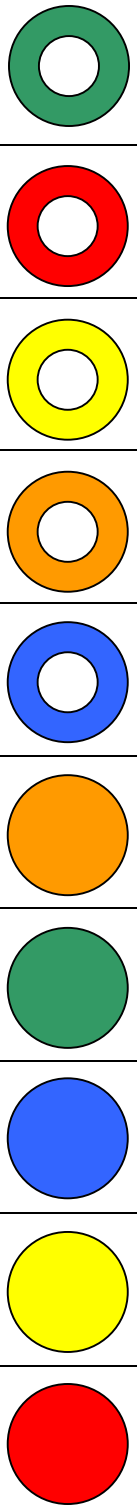

Plusaufgaben mit ganzen Zehnern

2

16 + 30 =	38 + 10 =
39 + 50 =	68 + 20 =
89 + 10 =	52 + 30 =
24 + 20 =	45 + 40 =
62 + 10 =	17 + 40 =

99
89
88
82
44
57
85
72
46
48

erstellt von Andrea Höpp-Vrzak für den Wiener Bildungsserver
www.lehrerweb.at www.kidsweb.at www.elternweb.at

2

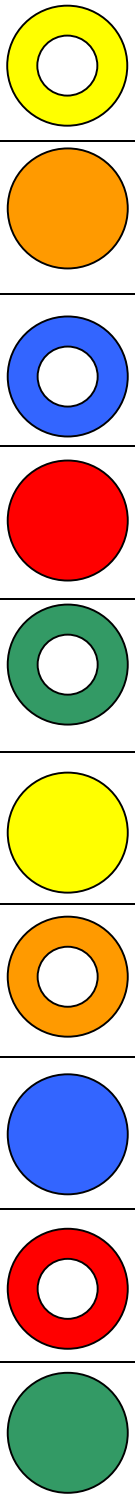

Plusaufgaben mit ganzen Zehnern

3

16 + 80 =	37 + 40 =
39 + 20 =	68 + 10 =
59 + 10 =	52 + 20 =
24 + 70 =	45 + 50 =
22 + 10 =	17 + 70 =

78
59
72
94
69
77
95
87
96
32

erstellt von Andrea Höpp-Vrzak für den Wiener Bildungsserver
www.lehrerweb.at www.kidsweb.at www.elternweb.at

3

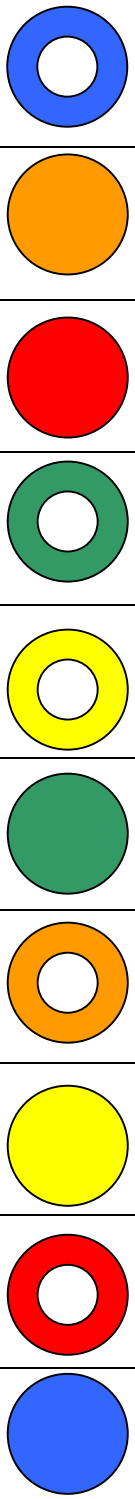

Plusaufgaben mit ganzen Zehnern

4

11 + 80 =	27 + 40 =
39 + 10 =	48 + 10 =
59 + 30 =	52 + 40 =
24 + 50 =	35 + 50 =
42 + 40 =	17 + 30 =

58
49
85
92
89
67
74
91
47
82

erstellt von Andrea Höpp-Vrzak für den Wiener Bildungsserver
www.lehrerweb.at www.kidsweb.at www.elternweb.at

4

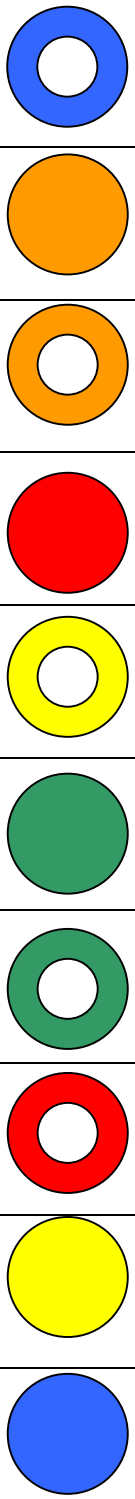

Plusaufgaben mit ganzen Zehnern

5

15 + 20 =	54 + 40 =
38 + 20 =	48 + 20 =
59 + 40 =	22 + 30 =
34 + 30 =	43 + 10 =
26 + 70 =	12 + 80 =

68
64
52
96
99
35
53
92
58
94

erstellt von Andrea Höpp-Vrzak für den Wiener Bildungsserver
www.lehrerweb.at www.kidsweb.at www.elternweb.at

5

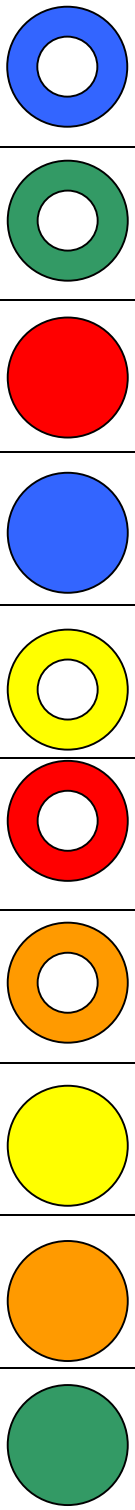